Name _____ Date _____

Circle groups of 10. Write the number to show the total amount of objects.

1. 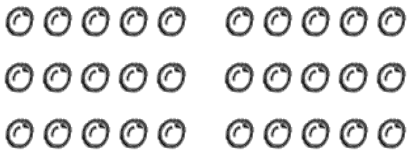 There are _____ grapes.	2. 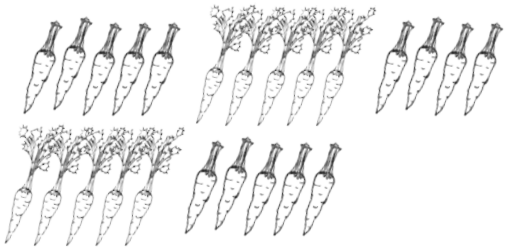 There are _____ carrots.
3. 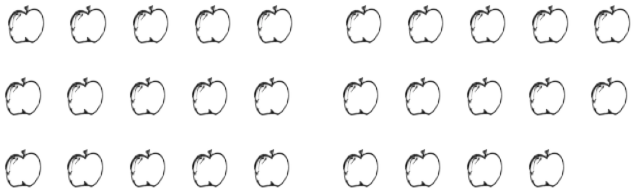 There are _____ apples.	4. 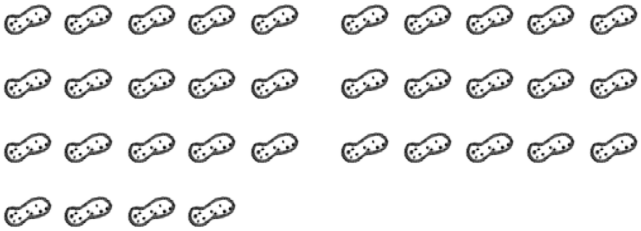 There are _____ peanuts.
5. 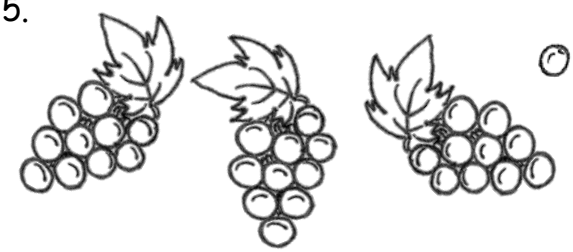 There are _____ grapes.	6. 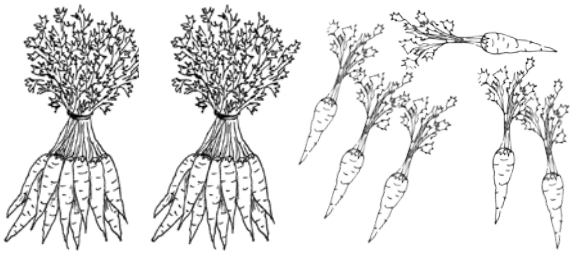 There are _____ carrots.
7. 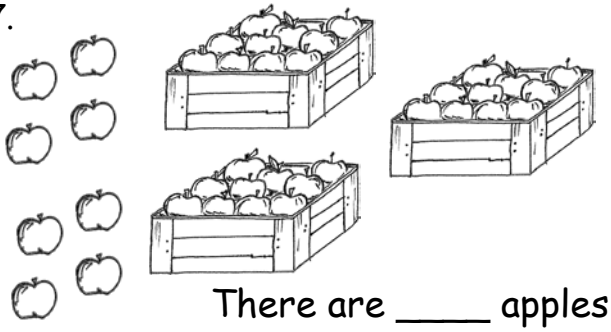 There are _____ apples.	8. 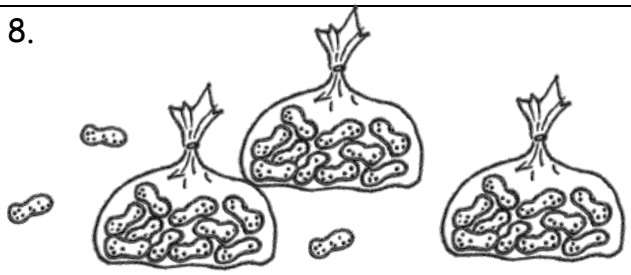 There are _____ peanuts.

BY-NC-SA This work is licensed under a Creative Commons Attribution-NonCommercial-ShareAlike 3.0 Unported License

Make a number bond to show tens and ones.

9.

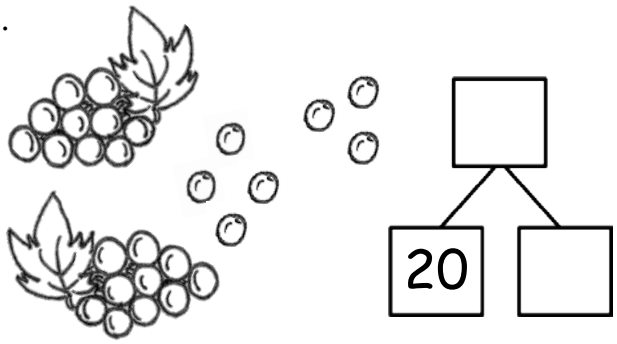

10.

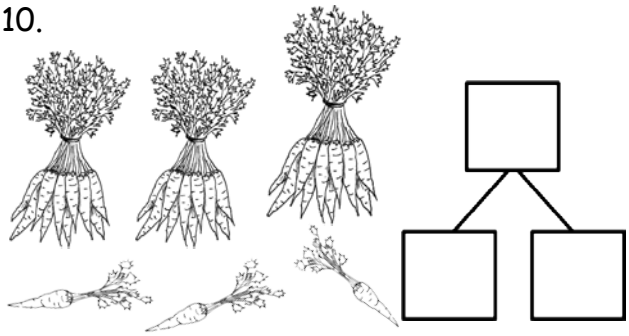

11.

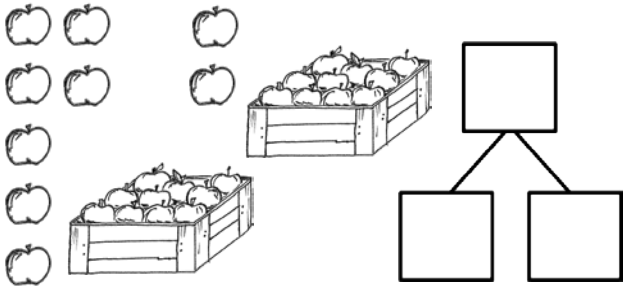

12.

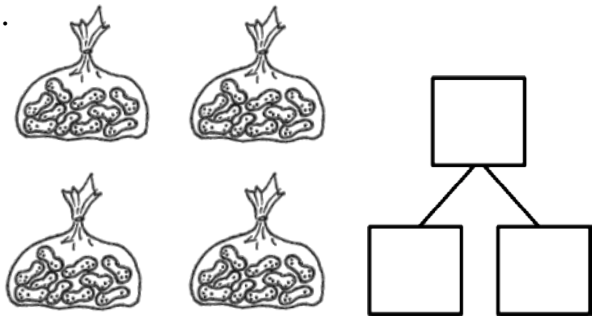

Make a number bond to show tens and ones. Circle tens to help.

13.

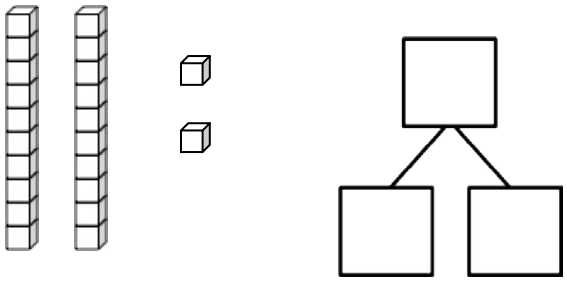

14.

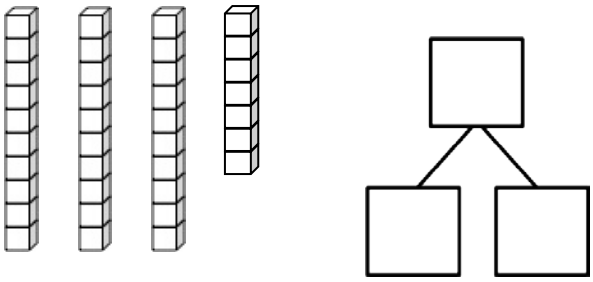

15.

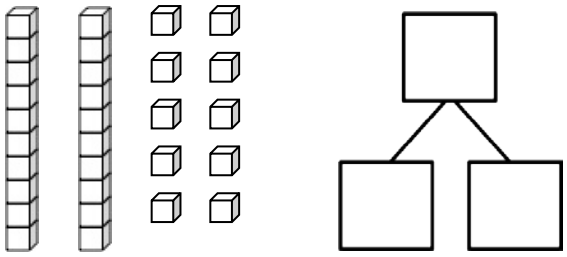

16.

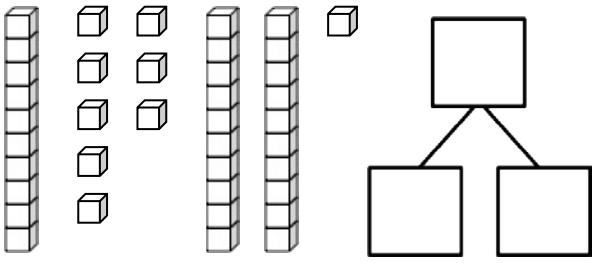

This work is licensed under a Creative Commons Attribution-NonCommercial-ShareAlike 3.0 Unported.License

Name _____ Date _____

Circle groups of 10. Write the number to show the total amount of objects.

1.

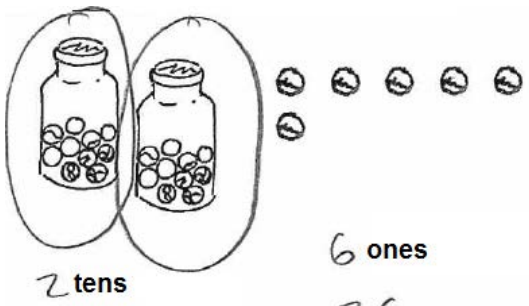

There are 26 marbles.

2.

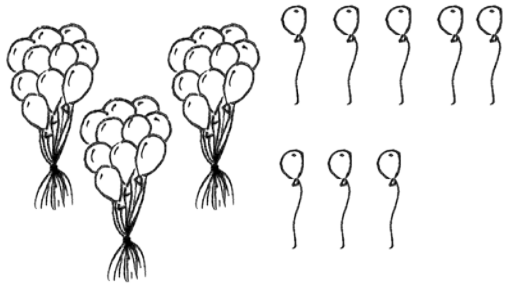

There are _____ balloons.

3.

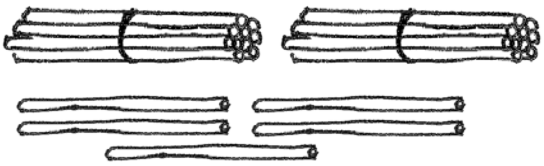

There are _____ straws.

4.

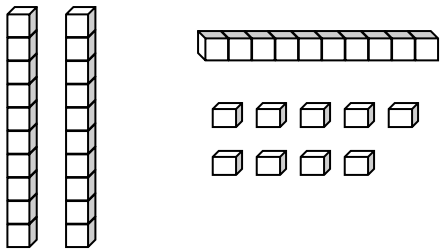

There are _____ cubes.

Make a number bond to show tens and ones. Circle tens to help. Write the number to show the total amount of objects.

5.

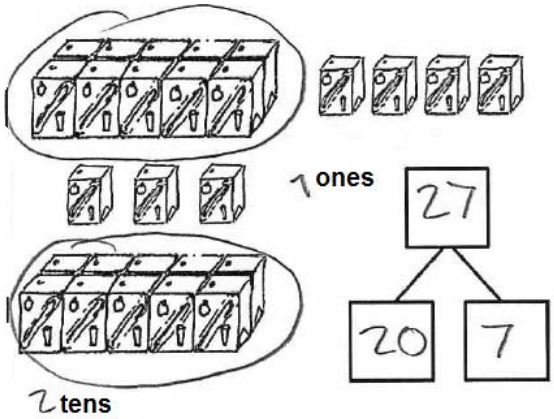

There are 27 juice boxes.

6.

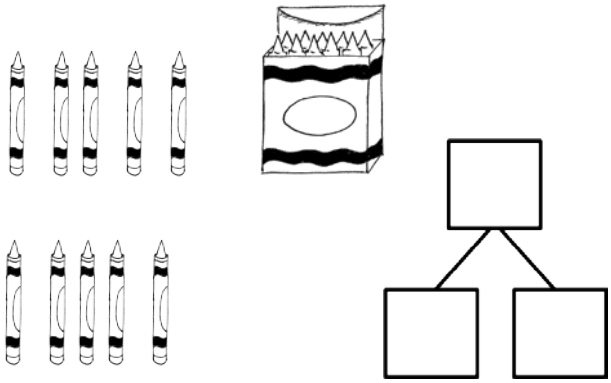

There are _____ crayons.

BY-NC-SA This work is licensed under a Creative Commons Attribution-NonCommercial-ShareAlike 3.0 Unported License

Make a number bond to show tens and ones. Circle tens to help. Write the number to show the total amount of objects.

7.

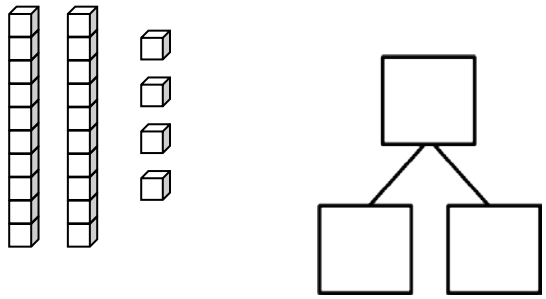

There are _____ cubes.

8.

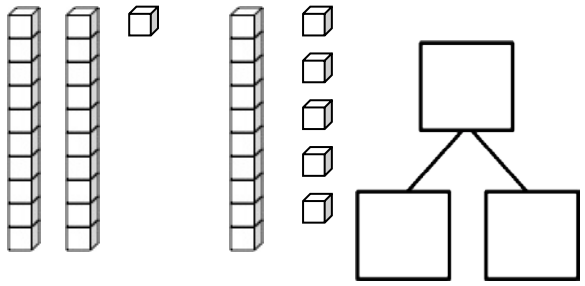

There are _____ cubes.

9.

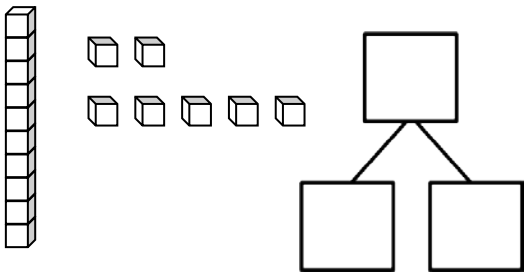

There are _____ cubes.

10.

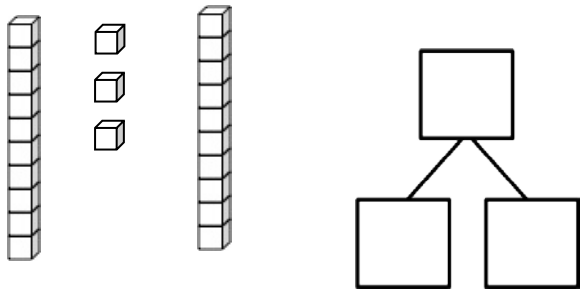

There are _____ cubes.

Make or complete a math drawing to show tens and ones. Complete the number bonds.

11.

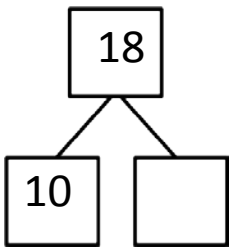

12.

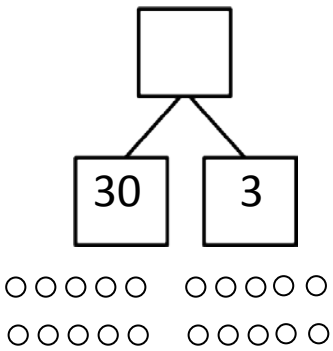

BY-NC-SA This work is licensed under a Creative Commons Attribution-NonCommercial-ShareAlike 3.0 Unported License