Name _____ Date _____

1.

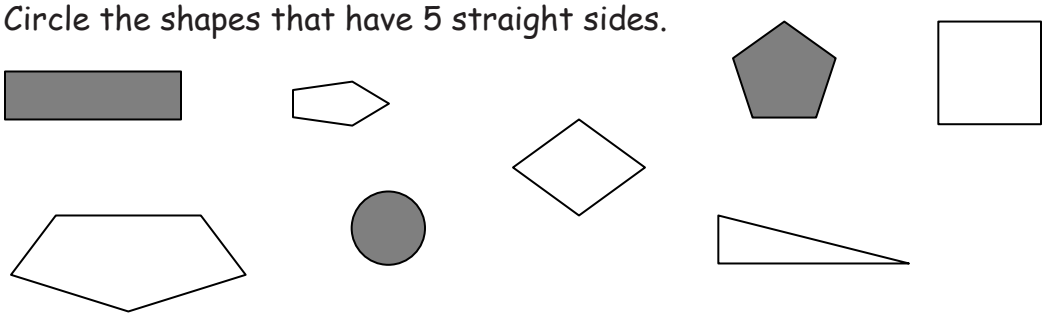

Circle the shapes that have 5 straight sides.

2.

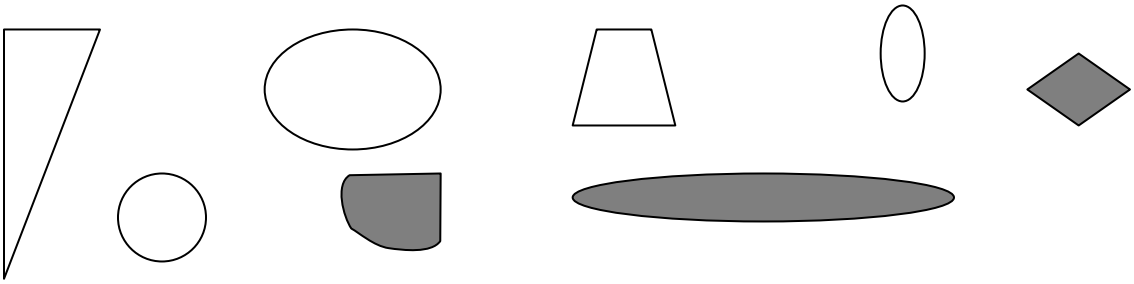

Circle the shapes that have no straight sides.

3.

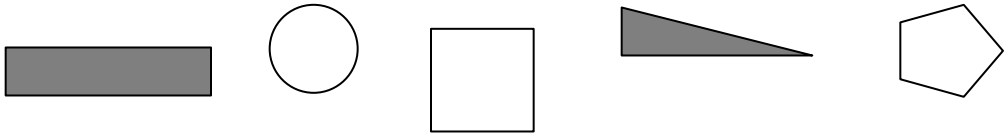

Circle the shapes where every corner is a square corner.

4.

b. Draw a shape that has 3 straight sides.	a. Draw another shape with 3 straight sides that is different from 4(a) and from the ones above.

This work is licensed under a Creative Commons Attribution-NonCommercial-ShareAlike 3.0 Unported.License

5.

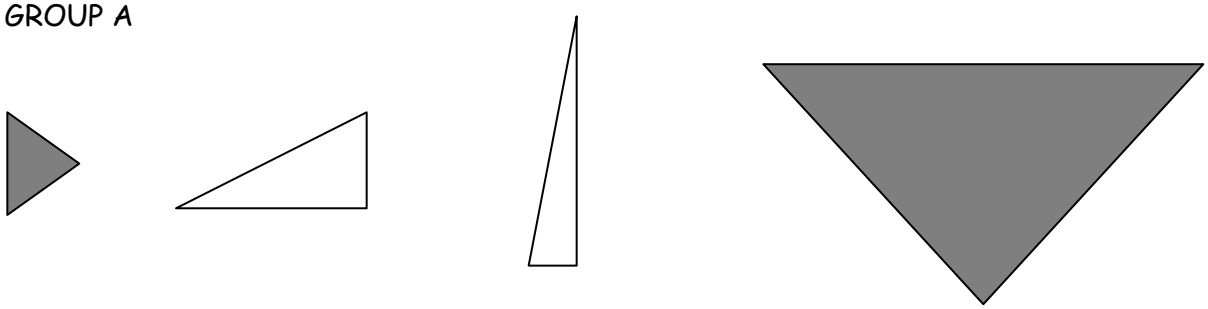

Which attributes, or characteristics, are the same for all of the shapes in Group A?

GROUP A

They all _____.

They all _____.

6.

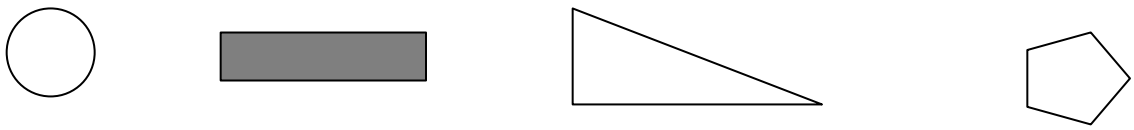

Circle the shape that best fits with Group A.

7. Draw 2 more shapes that would fit Group A.	8. Draw 1 shape that would **not** fit in Group A.

This work is licensed under a Creative Commons Attribution-NonCommercial-ShareAlike 3.0 Unported.License

Name _____ Date _____

1.

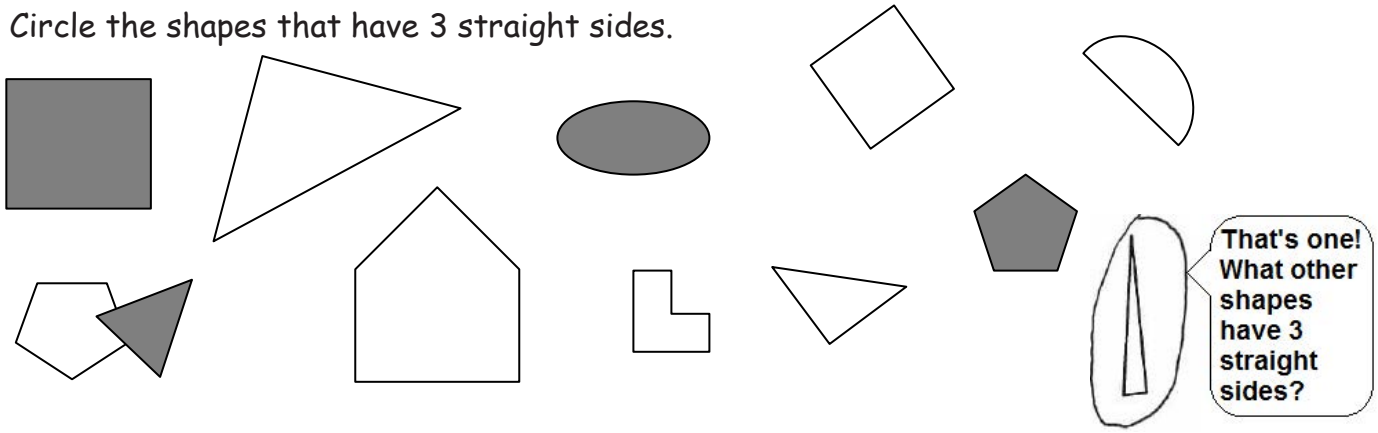

Circle the shapes that have 3 straight sides.

2.

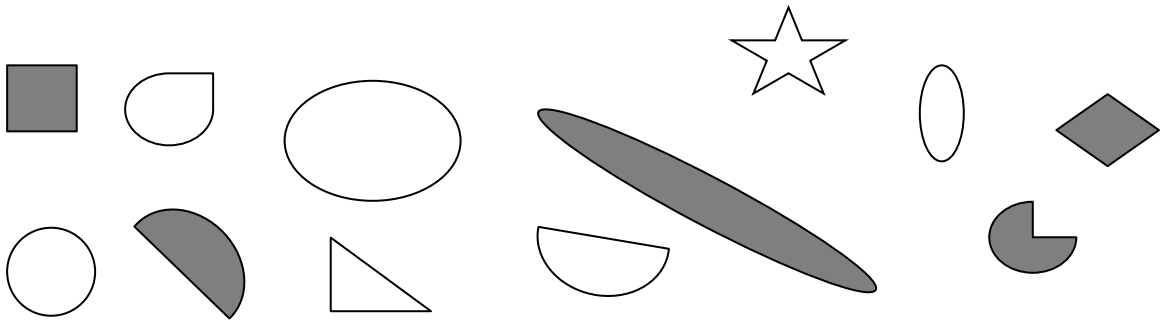

Circle the shapes that have no corners.

3.

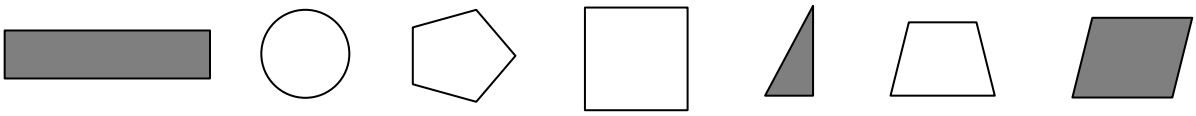

Circle the shapes that have only square corners. (90 degree / right angle)

4. a. Draw a shape that has 4 straight sides.

b. Draw another shape with 4 straight sides that is different from 4(a) and from the ones above.

This work is licensed under a Creative Commons Attribution-NonCommercial-ShareAlike 3.0 Unported.License

5.

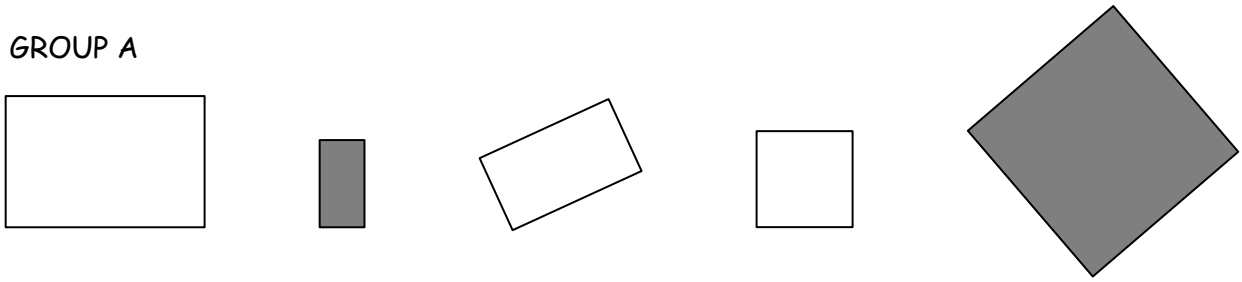

Which attributes, or characteristics, are the same for all of the shapes in Group A?

GROUP A

They all _____.

They all _____.

6.

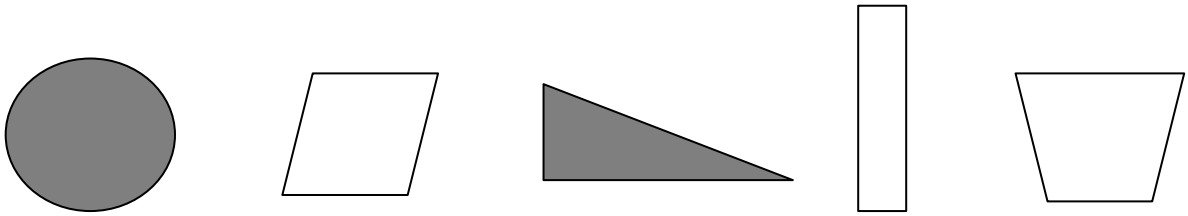

Circle the shape that best fits with Group A.

7. Draw 2 more shapes that would fit Group A.	8. Draw 1 shape that would **not** fit in Group A.

This work is licensed under a Creative Commons Attribution-NonCommercial-ShareAlike 3.0 Unported.License

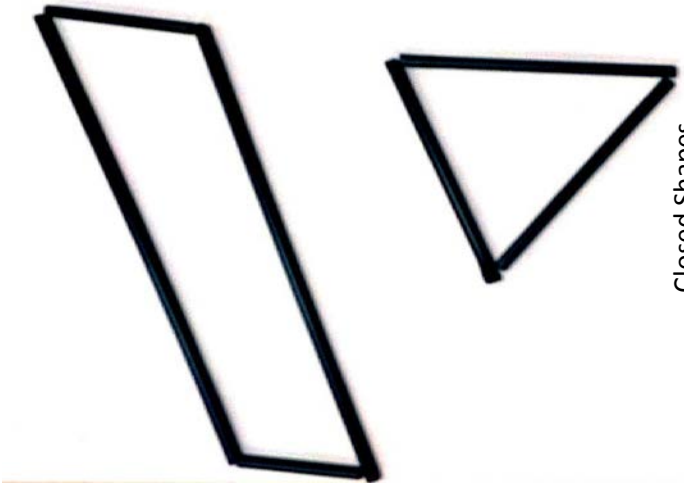

Closed Shapes

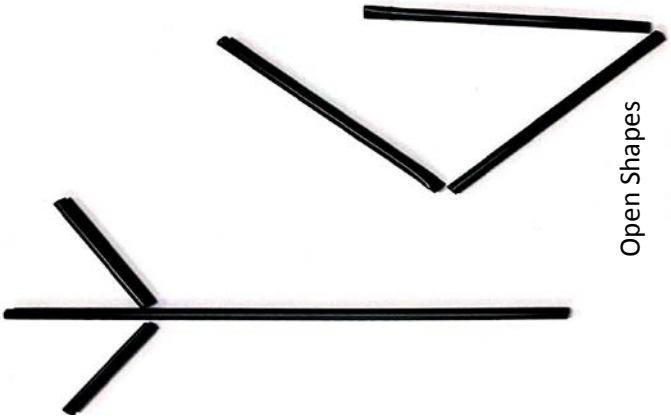

Open Shapes

open and closed shape images

This work is licensed under a Creative Commons Attribution-NonCommercial-ShareAlike 3.0 Unported.License