Name _____ Date _____

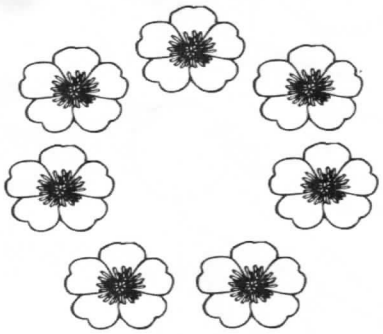

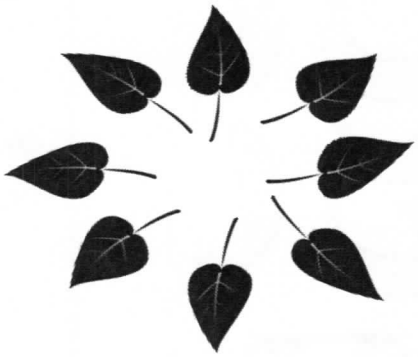

Count how many are in each group. Write the number in the box. Circle the smaller group.

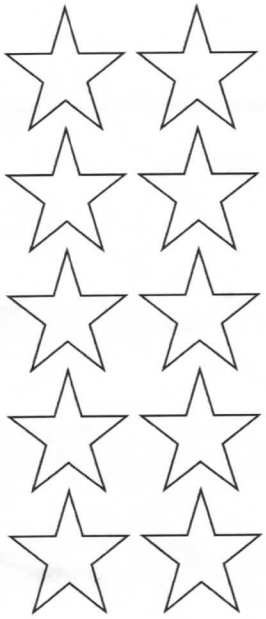

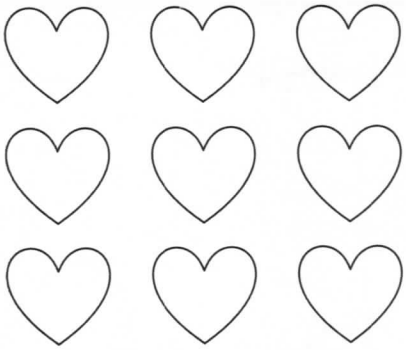

Which group is smaller -- 7 or 8?

This work is licensed under a Creative Commons Attribution-NonCommercial-ShareAlike 3.0 Unported.License

wed