Name _____

B

measurement

Use 2 different sized paperclips to measure objects.

Measure a...	BIG Paperclips	SMALL Paperclips
Pencil		
Crayon		
Book		
Desk		
Scissors		
Hand		

This was: Easy Just Right Hard
(Circle one)

© Miss Giraffe