Vehicle Subtraction

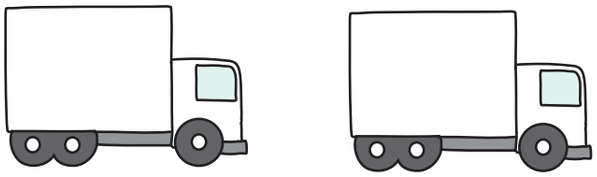

Count the vehicles. Then cross out the number of vehicles to subtract them. Write your answer in the box.

2 - 2 = ☐

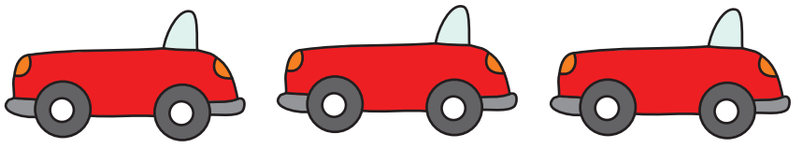

3 - 1 = ☐

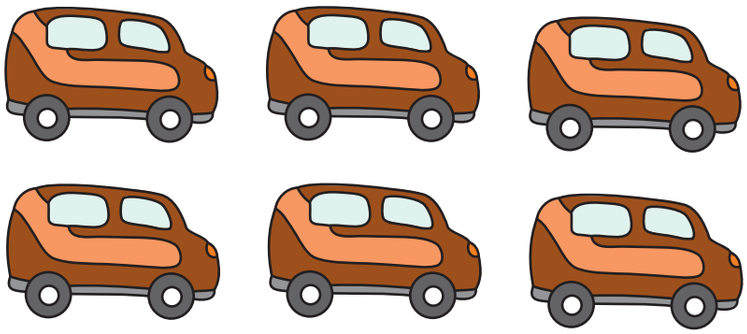

6 - 2 = ☐

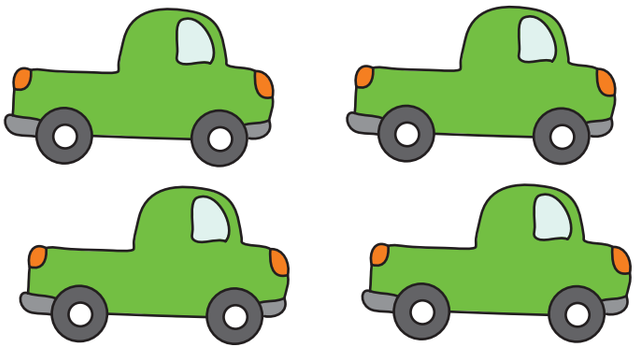

4 - 1 = ☐

© 2007 - 2021 Education.com

Vehicle Subtraction

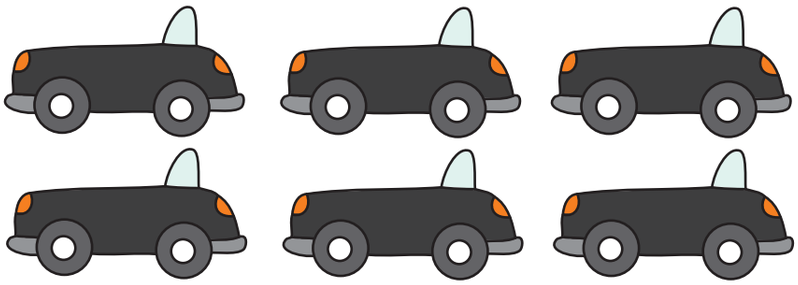

Count the vehicles. Then cross out the number of vehicles to subtract them. Write your answer in the box.

6 - 4 = ☐

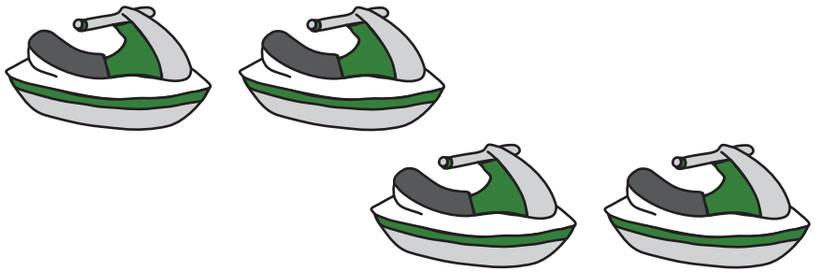

4 - 2 = ☐

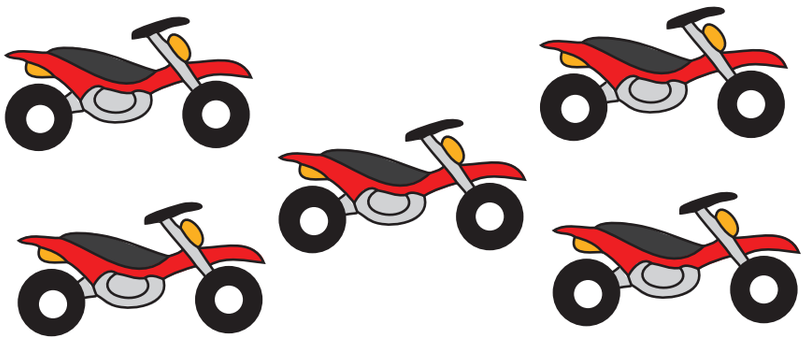

5 - 3 = ☐

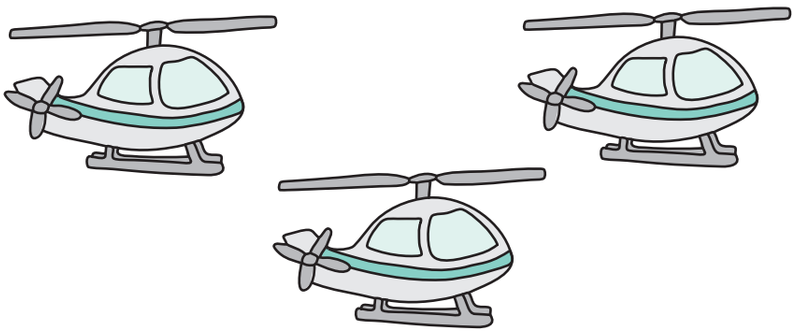

3 - 1 = ☐

© 2007 - 2021 Education.com