Name:_____

Ways to Make 5

Use the number bond to show ways to make 5. Then write the equations.

5 — 3, 2	○○○○○	___ + ___ = 5
5 — 5, 0	○○○○○	___ + ___ = 5
5 — 1, 4	○○○○○	___ + ___ = 5
5 — 0, 5	○○○○○	___ + ___ = 5
5 — 2, 3	○○○○○	___ + ___ = 5
5 — 4, 1	○○○○○	___ + ___ = 5

TenderLovingKindergarten 2017

TUE