Name _____ Date _____

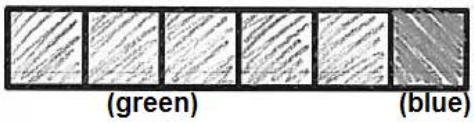

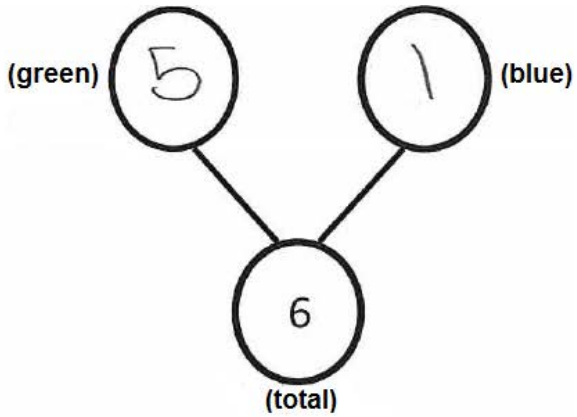

These squares represent cubes. Color 5 cubes green and 1 blue. Fill in the number bond.

(total) 6 is (green) 5 and (blue) 1

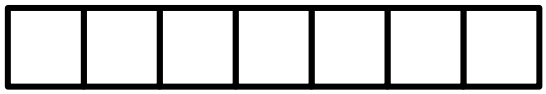

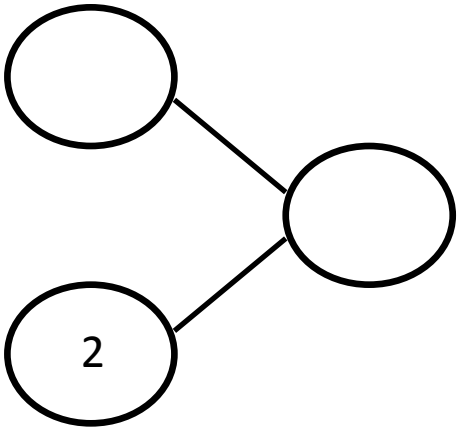

Color 5 cubes green and 2 blue. Fill in the number bond.

☐ is ☐ and ☐

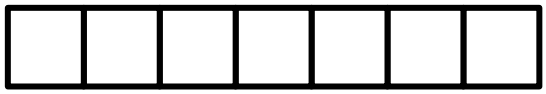

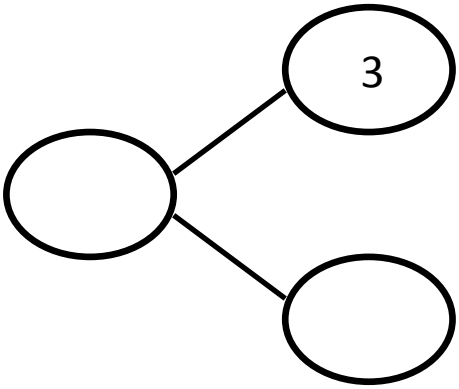

Color 4 cubes green and 3 blue. Fill in the number bond.

☐ is ☐ and ☐

This work is licensed under a Creative Commons Attribution-NonCommercial-ShareAlike 3.0 Unported.License